Measure the perimeter of each square, rectangle and triangle

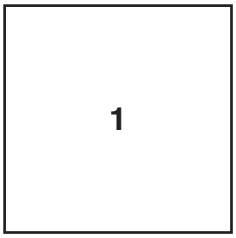

1) perimeter = _____ cm

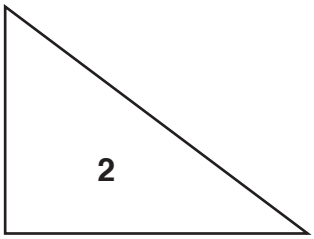

2) perimeter = _____ cm

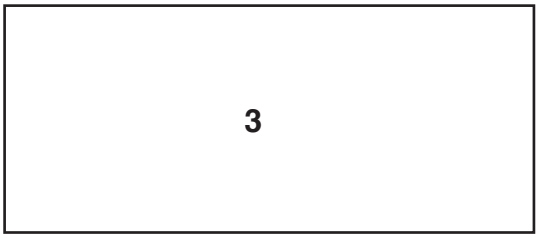

3) perimeter = _____ cm

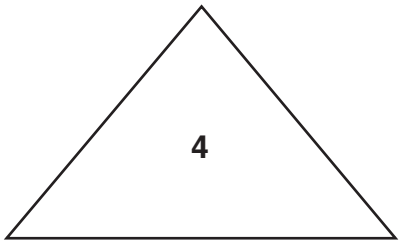

4) perimeter = _____ cm

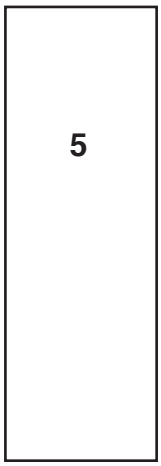

5) perimeter = _____ cm

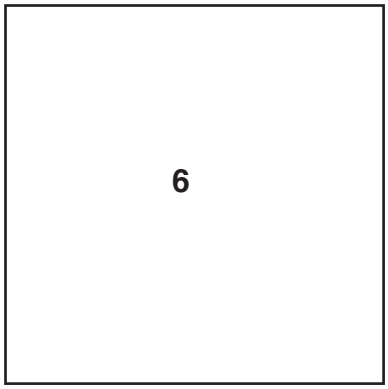

6) perimeter = _____ cm

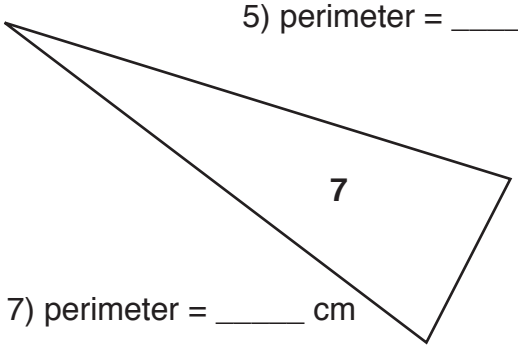

7) perimeter = _____ cm

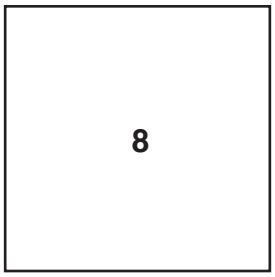

8) perimeter = _____ cm

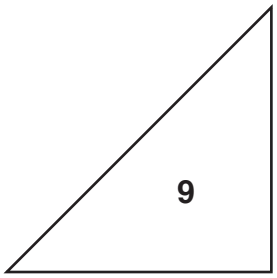

9) perimeter = _____ cm

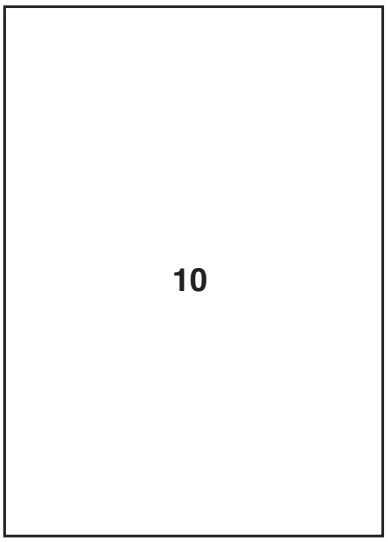

10) perimeter = _____ cm

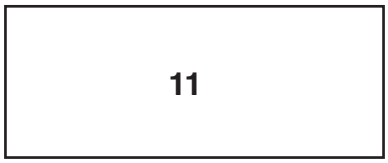

11) perimeter = _____ cm

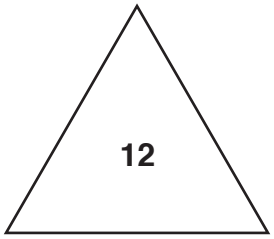

12) perimeter = _____ cm

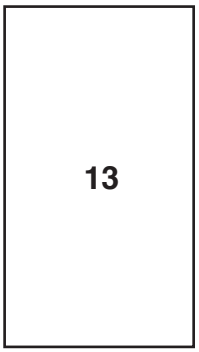

13) perimeter = _____ cm

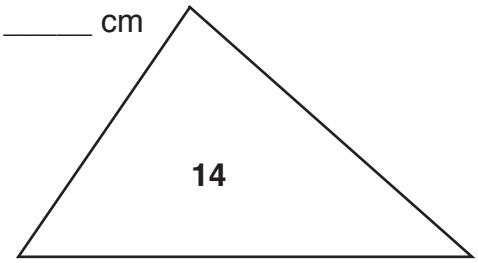

14)

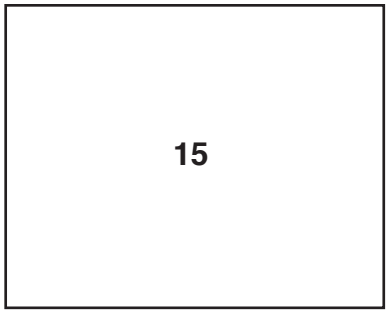

perimeter = _____ cm

15) perimeter = _____ cm